Name: _____

Date: _____

Percent

Write the percent of the shaded portion in each square.

a.

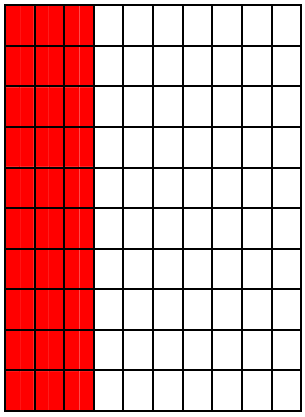

_____

b.

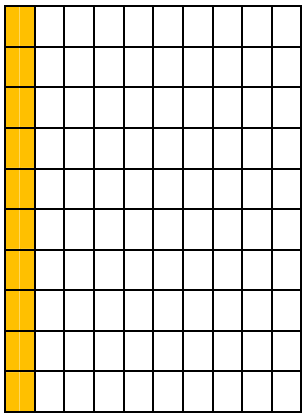

_____

c.

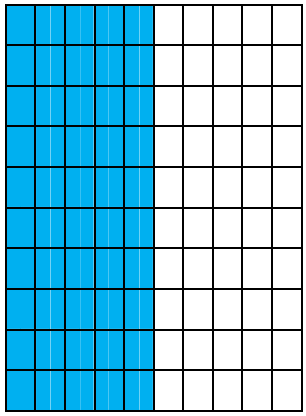

_____

d.

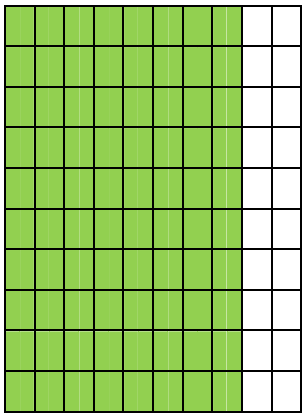

_____

e.

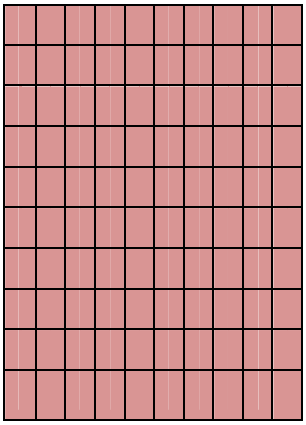

_____

f.

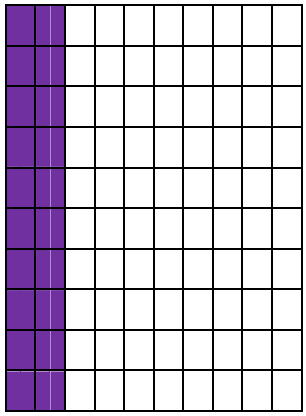

_____

Percent - ANSWER KEY

Write the percent of the shaded portion in each square.

a.

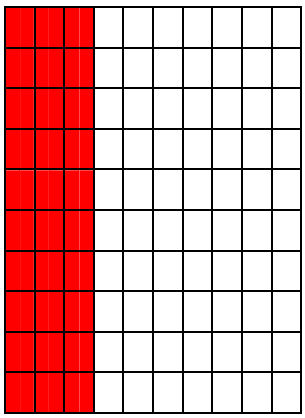

30%

b.

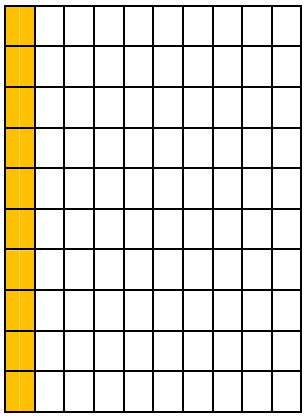

10%

c.

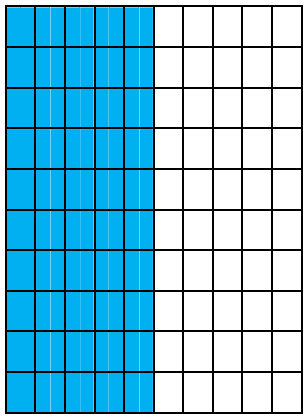

50%

d.

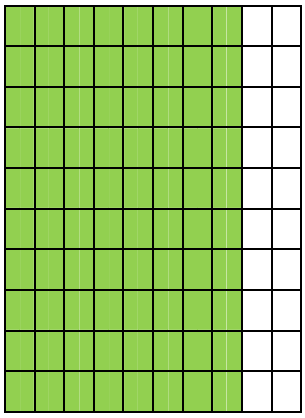

80%

e.

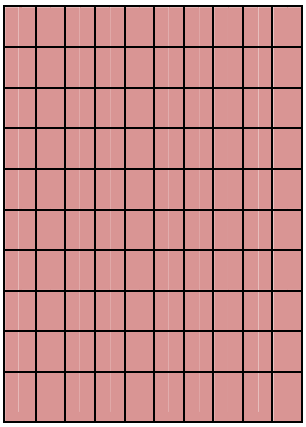

100%

f.

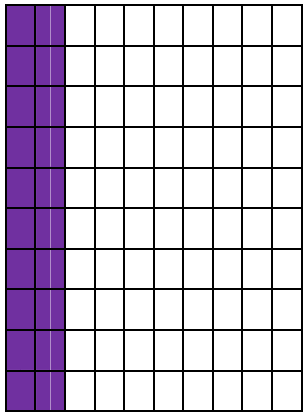

20%