Name: _____

Date: _____

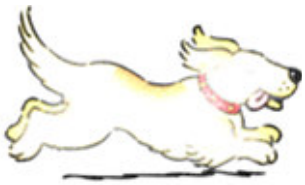

Fractions- Halves

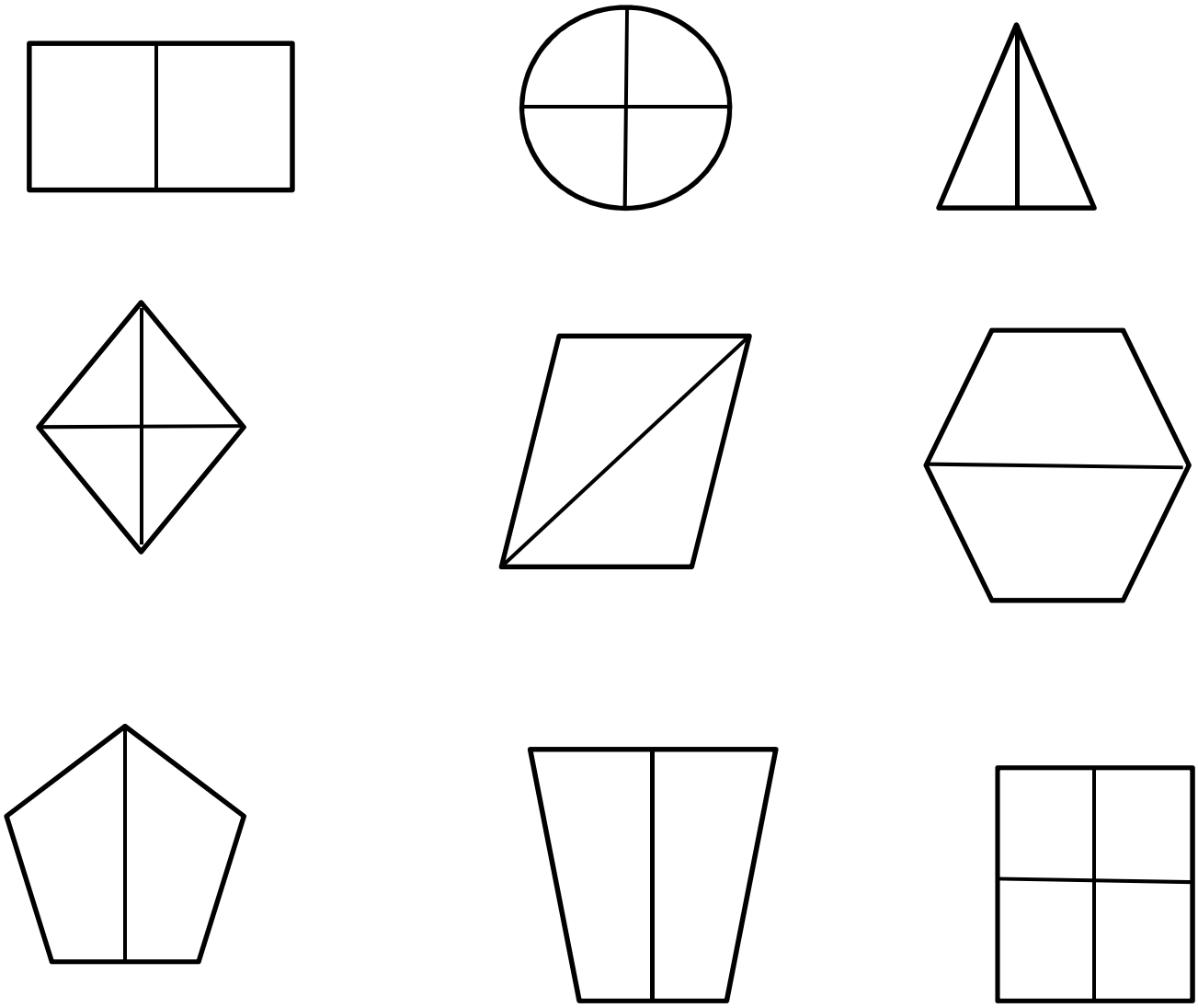

Color the shapes that show two halves.

Fractions- Halves - ANSWER KEY

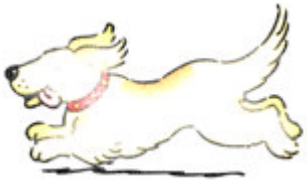

Color the shapes that show two halves.

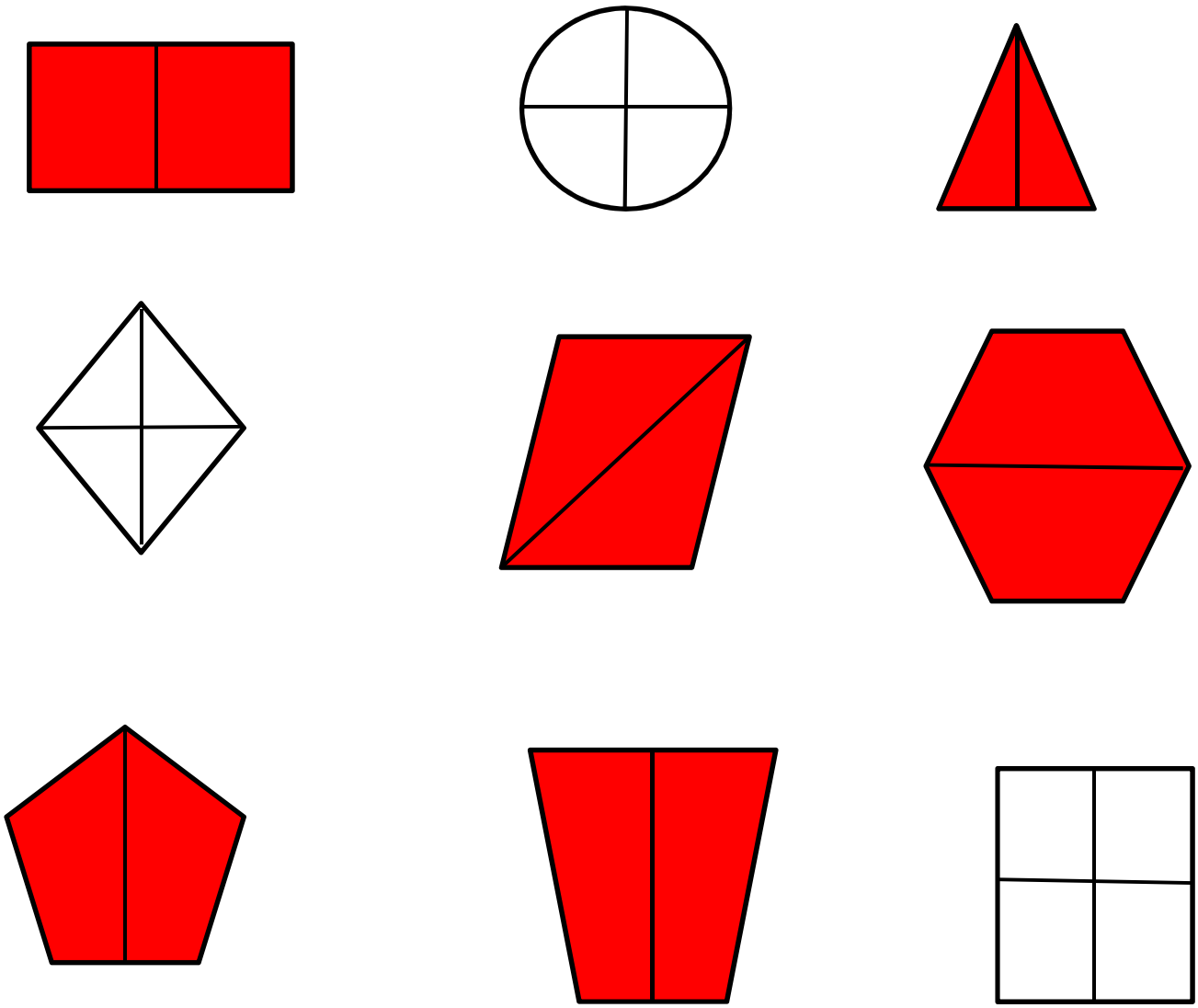